Name ..... Index Number .....

312/1
GEOGRAPHY
Paper 1
Nov. 2016
2¾ hours

Candidate's Signature.....

Date.....

THE KENYA NATIONAL EXAMINATIONS COUNCIL
Kenya Certificate of Secondary Education
GEOGRAPHY
Paper 1
2¾ hours

Instructions to candidates

*(a) This paper has **two** sections; **A** and **B**.*
*(b) Answer **all** the questions in section **A**.*
*(c) Answer **question 6** and any other **two** questions from section **B**.*
(d) All answers must be written in the answer booklet provided.
(e) This paper consists of 7 printed pages.
(f) Candidates should check the question paper to ascertain that all the pages are printed as indicated and that no questions are missing.
(g) Candidates should answer the questions in English.

© Kenya Certificate of Secondary Education 2016

SECTION A

*Answer **all** the questions in this section.*

1. (a) How does a sea breeze occur? (2 marks)

(b)

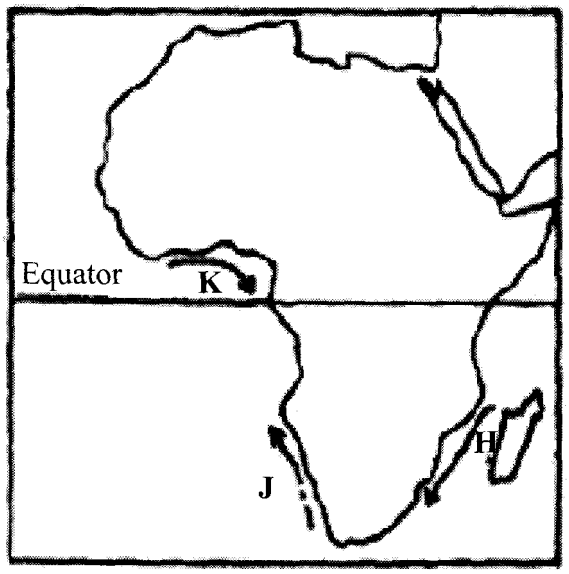

Use the map of Africa below to answer question (b) (i)

(i) Name the ocean currents marked **H**, **J** and **K**. (3 marks)

(ii) State **two** effects of a warm ocean current on the adjacent coastlands. (2 marks)

2. (a) Name **two** types of boundaries according to the plate tectonic theory. (2 marks)

(b) Give **three** effects of the movement of tectonic plates. (3 marks)

3.

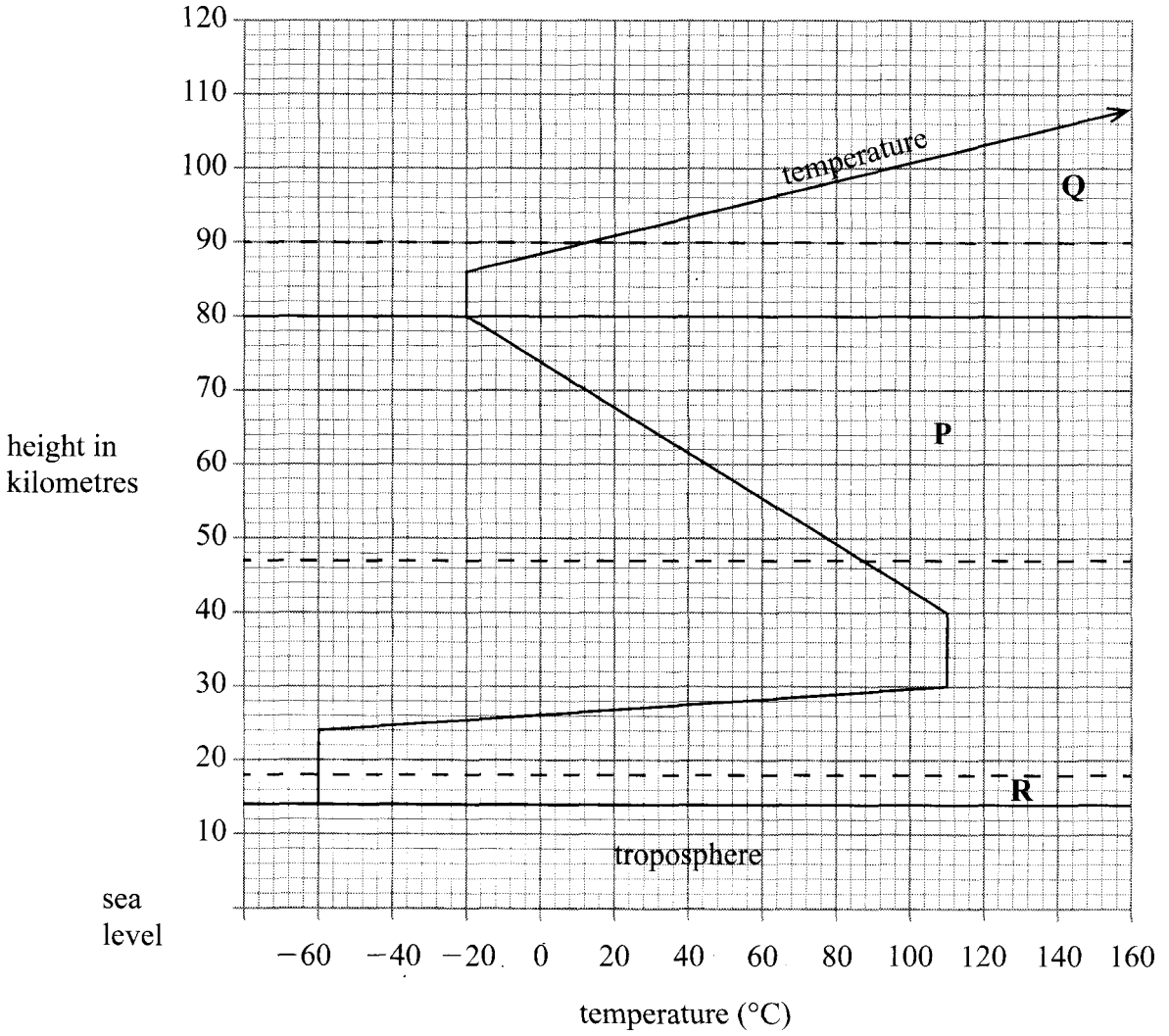

The diagram below represents the structure of the atmosphere. Use it to answer question (a).

The Structure of the Atmosphere

(a) Name:

(i) The parts marked **P** and **Q**. (2 marks)

(ii) The layer of discontinuity marked **R**. (1 mark)

(b) State **two** characteristics of weather conditions in the troposphere. (2 marks)

4.

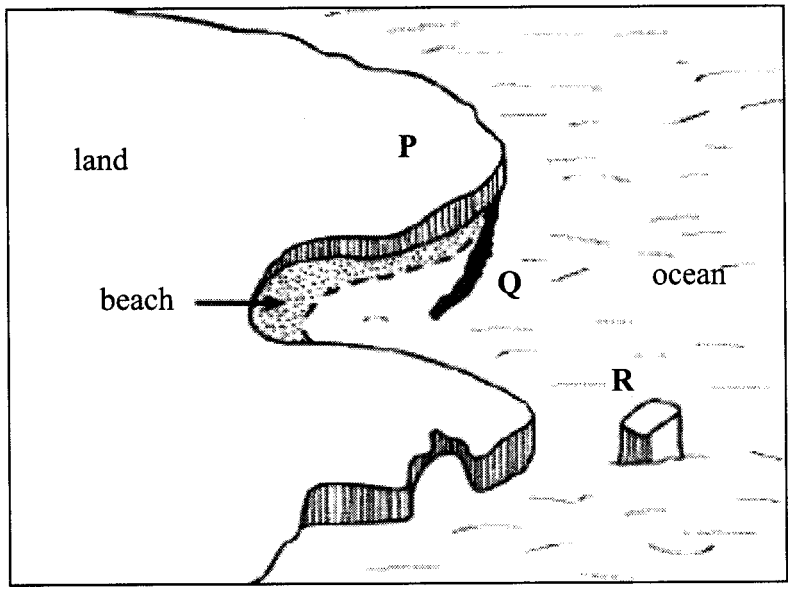

The diagram below shows coastal features.

(a) Name the features marked **P**, **Q** and **R**. (3 marks)

(b) State **two** conditions necessary for the formation of a beach. (2 marks)

5. Name the **three** major deserts in Africa. (3 marks)

SECTION B

*Answer question **6** and any other **two** questions from this section.*

6. Study the map of **Kitale 1:50,000** (sheet 75/3) provided and answer the following questions.

(a) (i) Identify **two** human made features found at the grid square 2320. (2 marks)

(ii) What is the altitude of the highest point in the area covered by the map? (2 marks)

(iii) Give **three** types of natural vegetation found in the area covered by the map. (3 marks)

(b) (i) What is the bearing of the air photo principal point at grid square 3426 from the air photo principal point at grid square 2931? (2 marks)

(ii) Measure the distance of the dry weather road (C640) from the junction at point M (345142) from the junction at point N (416201) Give your answer in kilometers. (2 marks)

(c) (i) Using a scale of 1 cm to represent 40 metres, draw a cross-section from grid reference 410180 to grid reference 500180. (4 marks)

(ii) On the cross-section mark and name the following:

- a dry weather road; (1 mark)
- River Kaptarit (1 mark)
- a ridge. (1 mark)

(iii) Calculate the (VE) vertical exaggeration of the section. (2 marks)

(d) Citing evidence from the map, identify **five** social services offered in Kitale. (5 marks)

7. (a) (i) Name **two** types of submerged highland coasts. (2 marks)

(ii) Identify **two** resultant features of the emerged highland coasts. (2 marks)

(b) State **three** factors influencing deposition by ocean waves. (3 marks)

(c) With the aid of labelled diagrams, describe the formation of the following coastal features:

(i) Fringing reef; (5 marks)

(ii) Spit. (5 marks)

(d) Explain the significance of oceans to human activities. (8 marks)

8. (a) (i) What is a lake? (2 marks)

(ii) Name **two** crater lakes in Kenya. (2 marks)

(b) Describe how each of the following lakes are formed:

(i) corrie lake; (4 marks)

(ii) oasis; (4 marks)

(iii) lagoon. (4 marks)

(c) (i) Give **three** reasons why some lakes in Kenya have saline water. (3 marks)

(ii) Explain how each of the following has affected lakes in Kenya:

- deforestation (2 marks)
- industrialisation (2 marks)
- water needs. (2 marks)

9. (a) (i) Name **three** types of faults. (3 marks)

(ii) Apart from compressional forces, explain **two** other processes that may cause faulting. (4 marks)

(b) With the aid of diagrams, describe how compressional forces may have led to the formation of the Great Rift Valley. (8 marks)

(c) Explain **five** ways in which faulting is of significance to human activities. (10 marks)

10. (a) Differentiate between magma and lava. (2 marks)

(b)

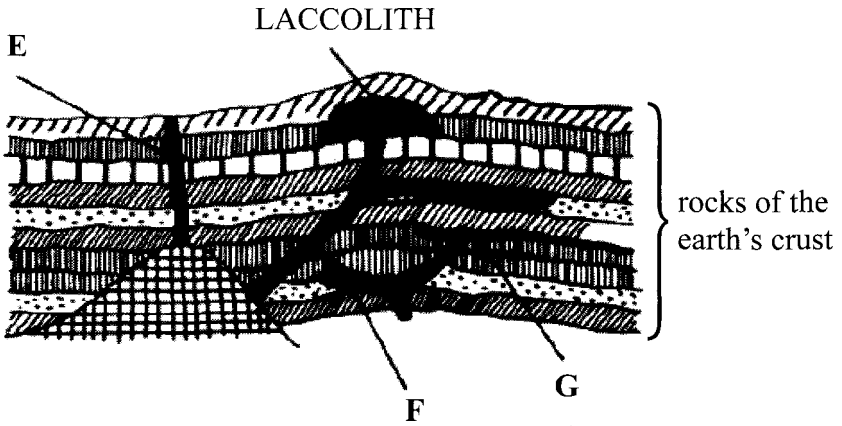

The diagram below shows some intrusive volcanic features.

Name the features marked **E**, **F**, and **G**. (3 marks)

(c) Describe how the following features are formed and for each give an example from Kenya:

(i) a crater (3 marks)

(ii) a geyser (5 marks)

(iii) a lava plateau. (4 marks)

(d) Explain **four** ways in which volcanic features influence human activities. (8 marks)

THIS IS THE LAST PRINTED PAGE

BLANK PAGE